Unit 6: Graphs

Linear Graphs

All straight line graphs are in the form:
y = mx + c

y = m x + c

Gradient — y intercept

The gradient is a measure of how steep the graph is

The y - intercept is which number on the y axis the graph goes through

Formula for finding the gradient

$$\frac{Change\ in\ y}{Change\ in\ x} = \frac{y - y_1}{x - x_1}$$

Finding the gradient

Pick two points on the line

Label your first point (x and y)

Label your second point (x_2 and y_2)

Substitute the points into the formula

Finding the equation of a line form two points

A line passes through the points (4,7) and (8,15). Find the equation of the line.

Gradient = $\frac{y-y_1}{x-x_1}$

Gradient = $\frac{7-15}{4-8} = -\frac{8}{-4} = -2$

$y = mx + c$

$y = -2x + c$

$7 = -2(4) + c$

$7 = -8 + c$

$15 = c$ $\quad y = -2x + 15$

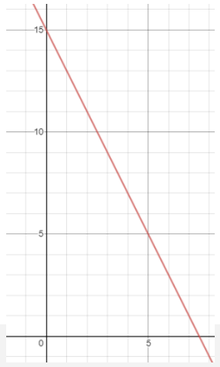

Step 1: Find the gradient

Step 2 : Pick a point

Step 3 : Use gradient and point to find the equation

The coordinates of a midpoint of a line segment is

$$\left(\frac{x_1 + x_2}{2}, \frac{y_1 + y_2}{2}\right)$$

Quadratic Graphs

Positive Quadratic Graphs have a U shape

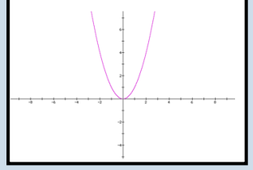

Negative Quadratic Graphs have a ∩ shape

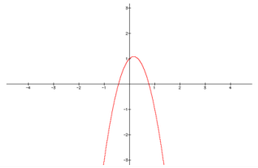

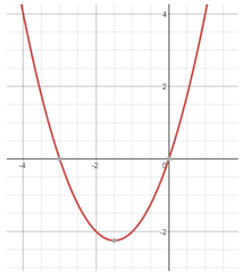

Plot the graph of y= x² + 3x

x	-4	-3	-2	-1	0	1	2
y = x² + 3x	4	0	-2	-2	0	4	10

Finding the roots of quadratic graphs

You can find the roots of a quadratic graphs by factorising

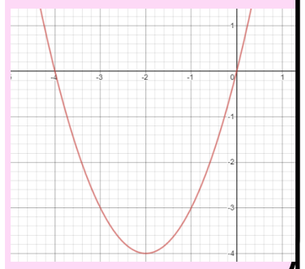

Sketch the graph for this equation

$y = x^2 + 4x$

$y = x(x + 4)$

Step 1 : Factorise

Step 2 : Set each bracket to zero

Step 3 : Solve to find your roots

Step 4, set x equal to zero to find the y intercept

Step 5, ∩ or U shape?

Travel Graphs

Speed Distance Time Graphs

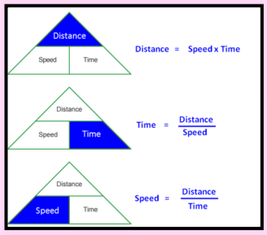

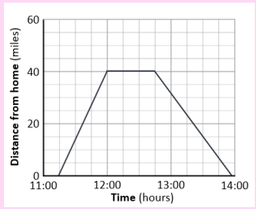

A distance-time graph **plots the distance an object travels against** the **time it takes it to travel.**

This the **gradient** of the line and tells us the **rate of change** of distance with respect to time.

For a distance-time graph, the rate of change is the **speed**.

Velocity Time Graphs

Velocity is defined as the rate of travel of an object, along with its direction. **Velocity** tells you how fast an object is moving as well as in what direction it is moving.

The **gradient** of a velocity time graph represents acceleration

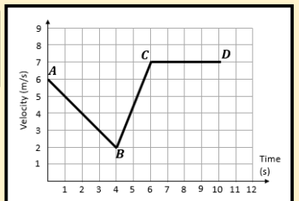

Determine the acceleration from:

a) A to B: $-4 \div 4 = -1\ m/s^2$

b) B to C: $5 \div 2 = 2.5\ m/s$

c) C to D: $0\ m/s^2$

The area under a velocity time graph represents distance travelled

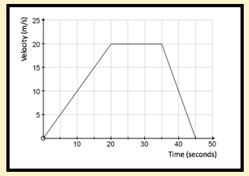

Find the total distance travelled.

Using whole trapezium:

$$\frac{15 + 45}{2} \times 20 = 600\ m$$

Cubic, Reciprocal and Circular Graphs

Cubic Graphs

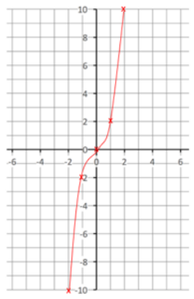

Cubic equations are in this form

$y = ax^3 + bx^2 + cx + d$

$y = x^3 + x$

x	-2	-1	0	1	2
y	-10	-2	0	2	10

Reciprocal Graphs

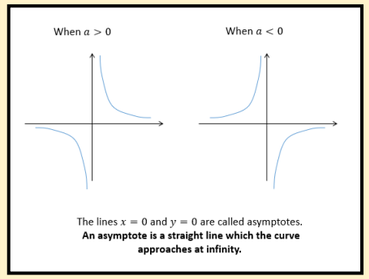

A reciprocal equation will be in this form

$$y = \frac{a}{x}$$

a is a constant while x is a variable, so we might have $y = \frac{3}{x}$

The lines $x = 0$ and $y = 0$ are called asymptotes.
An asymptote is a straight line which the curve approaches at infinity.

Equation of a Circle

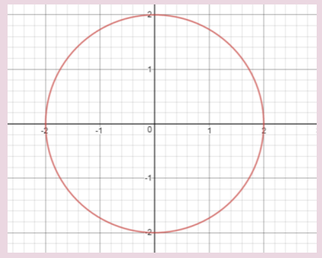

The equation of a circle can be expressed in the form

$x^2 + y^2 = r^2$

Where r is the radius

$x^2 + y^2 = 4$